Name:	Date:

Money

Directions: Identify the coins and the bills and how much they are worth.

Word Bank:

nickel penny dollar dime quarter

one five ten twenty hundred cent

Coin or Bill	Name	Worth
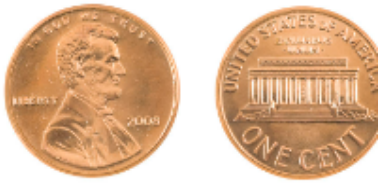		
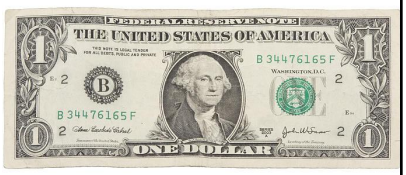		
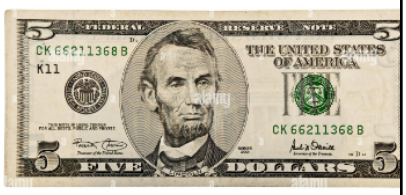		
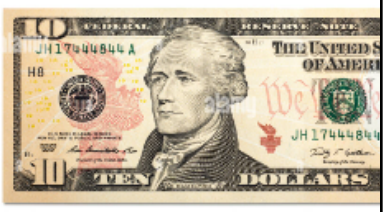		

Coin or Bill	Name	Worth
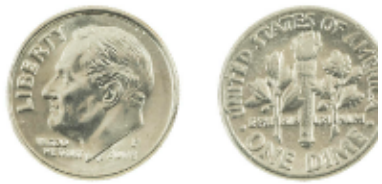		
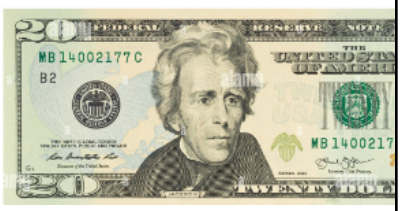		
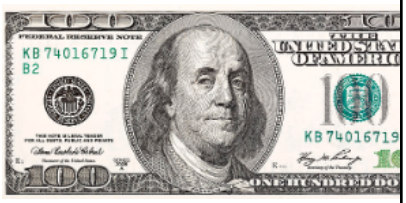		
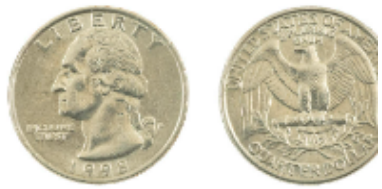		
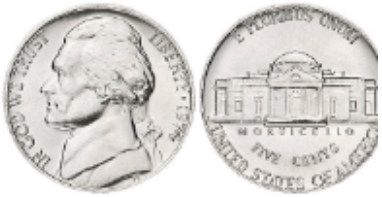		

Symbols

$	¢